Colour one tenth ($\frac{1}{10}$) of each shape.

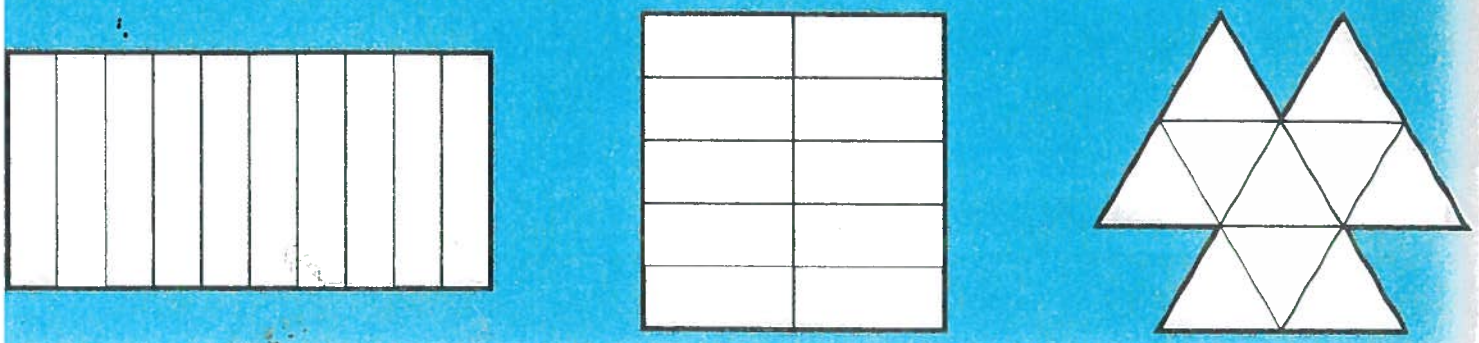

Tick (✓) the shapes which show tenths.

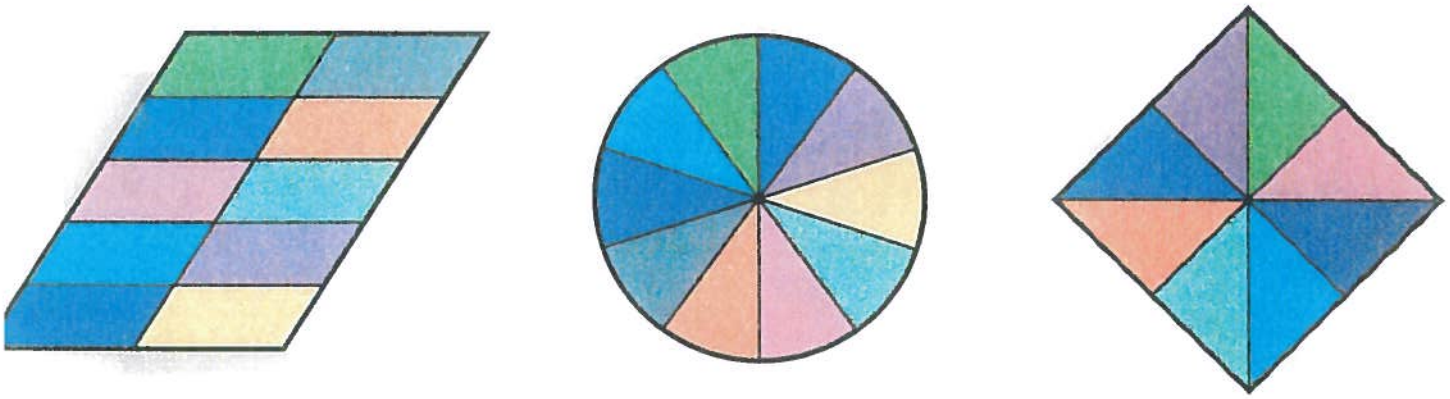

Colour

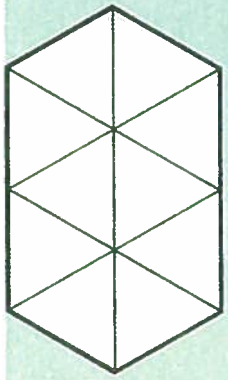

three tenths red

seven tenths blue

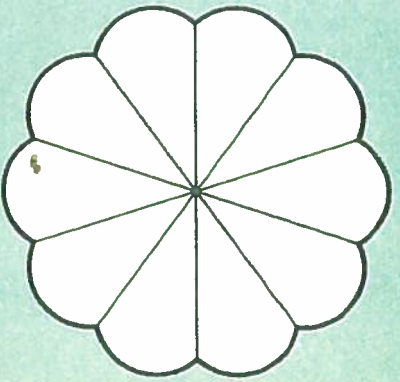

two tenths orange

eight tenths green.

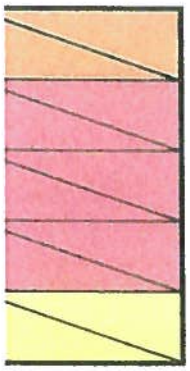

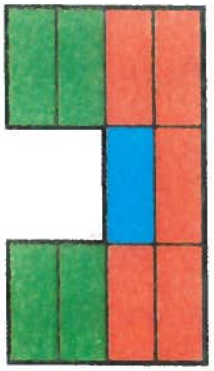

What fraction of each shape is

orange _____

pink _____

yellow _____

red _____

blue _____

green? _____

Nine tenths of a shape is red.
What fraction of the shape is **not** red? _____